LESSON #1

1

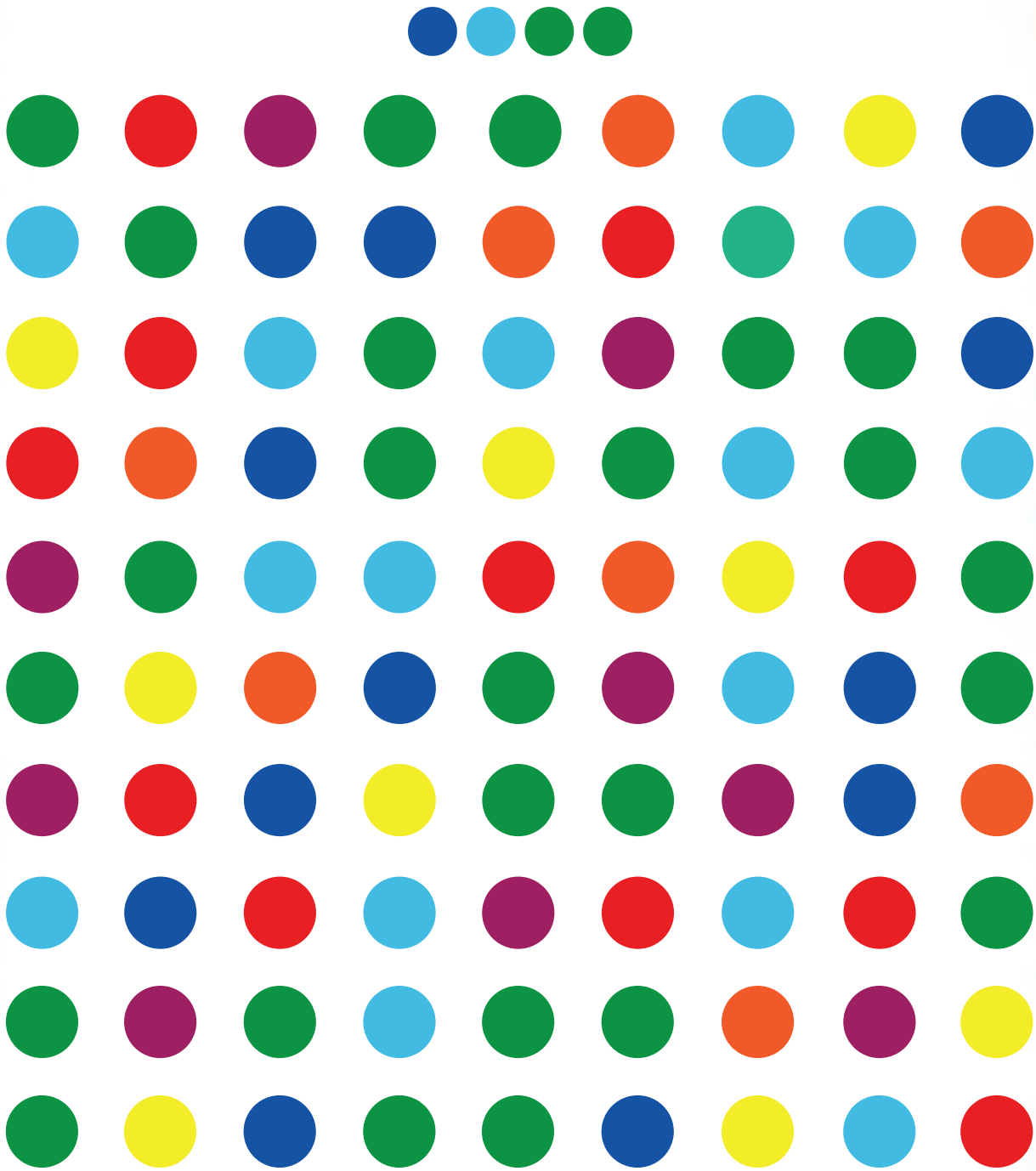

Find and circle the pattern shown below on the grid.

2 Solve each of the pentomino puzzles with the given pieces.

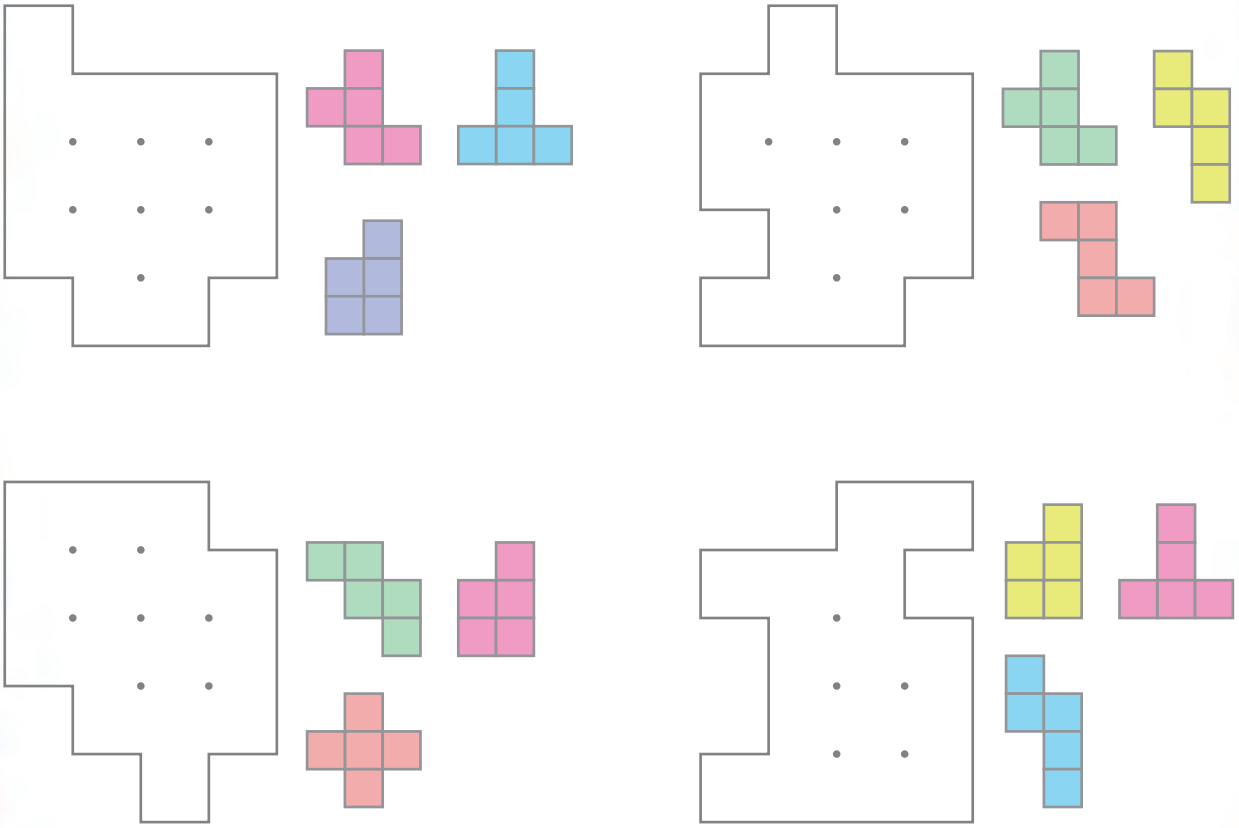

3 Draw the shape that comes next.

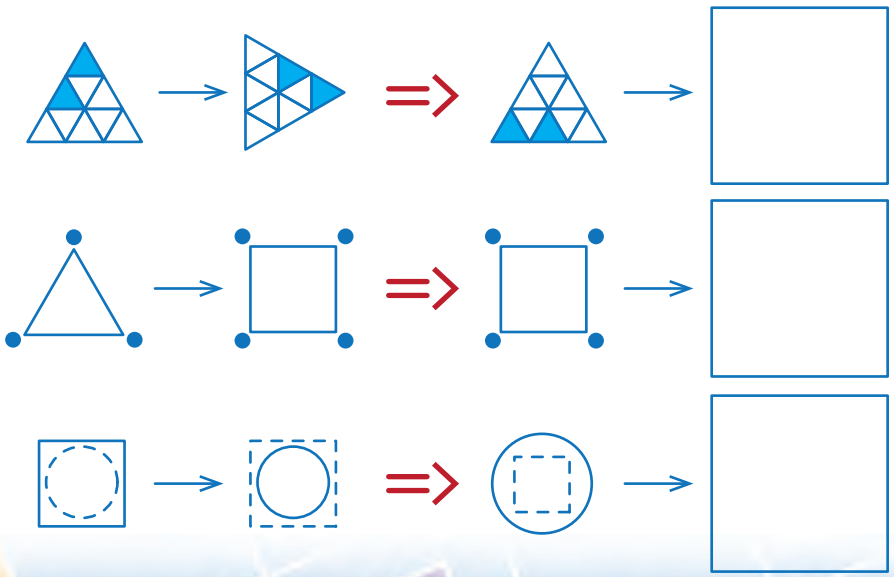