Count by 2s

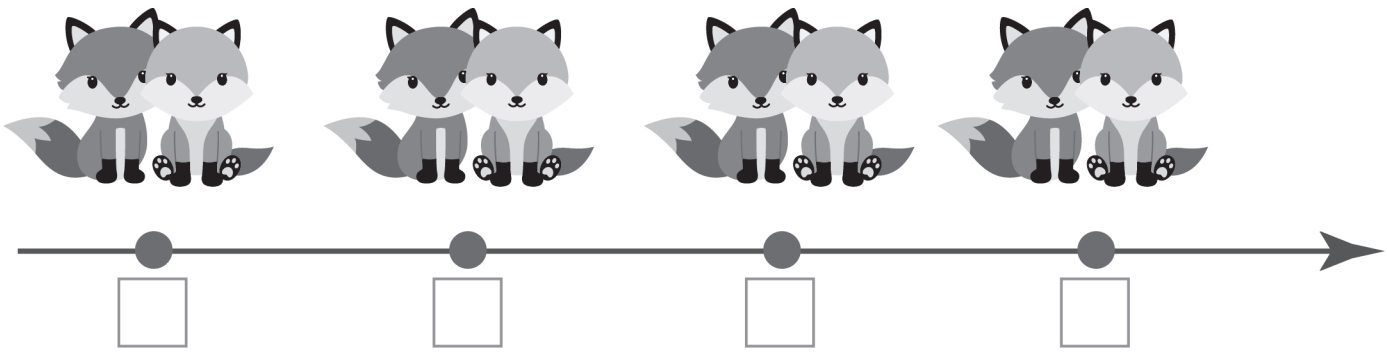

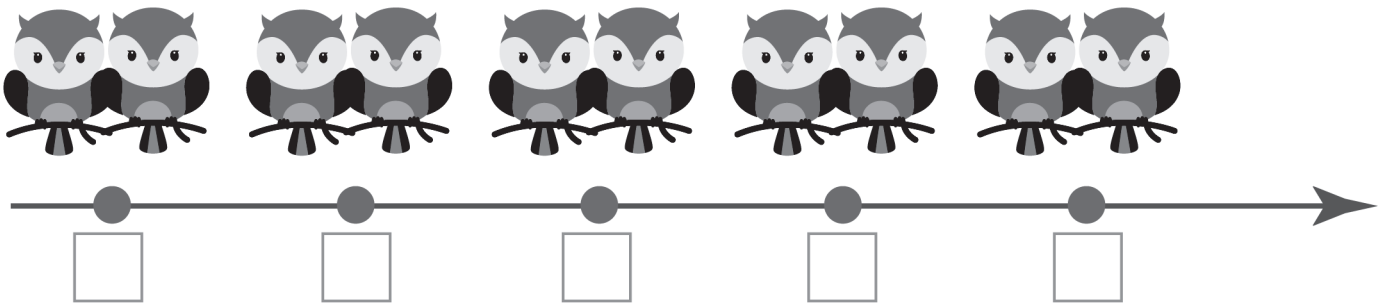

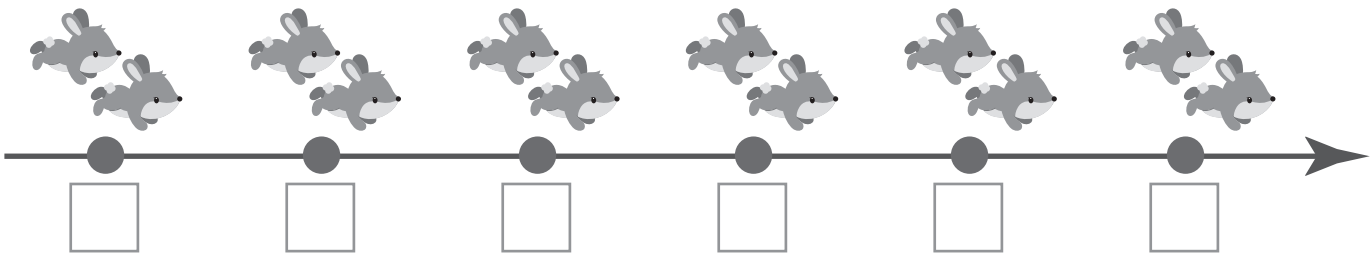

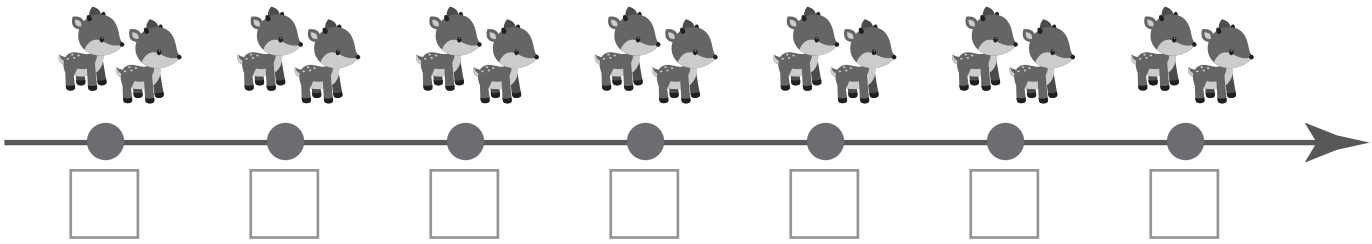

Write each step on the number line

Count by 2s from the given number

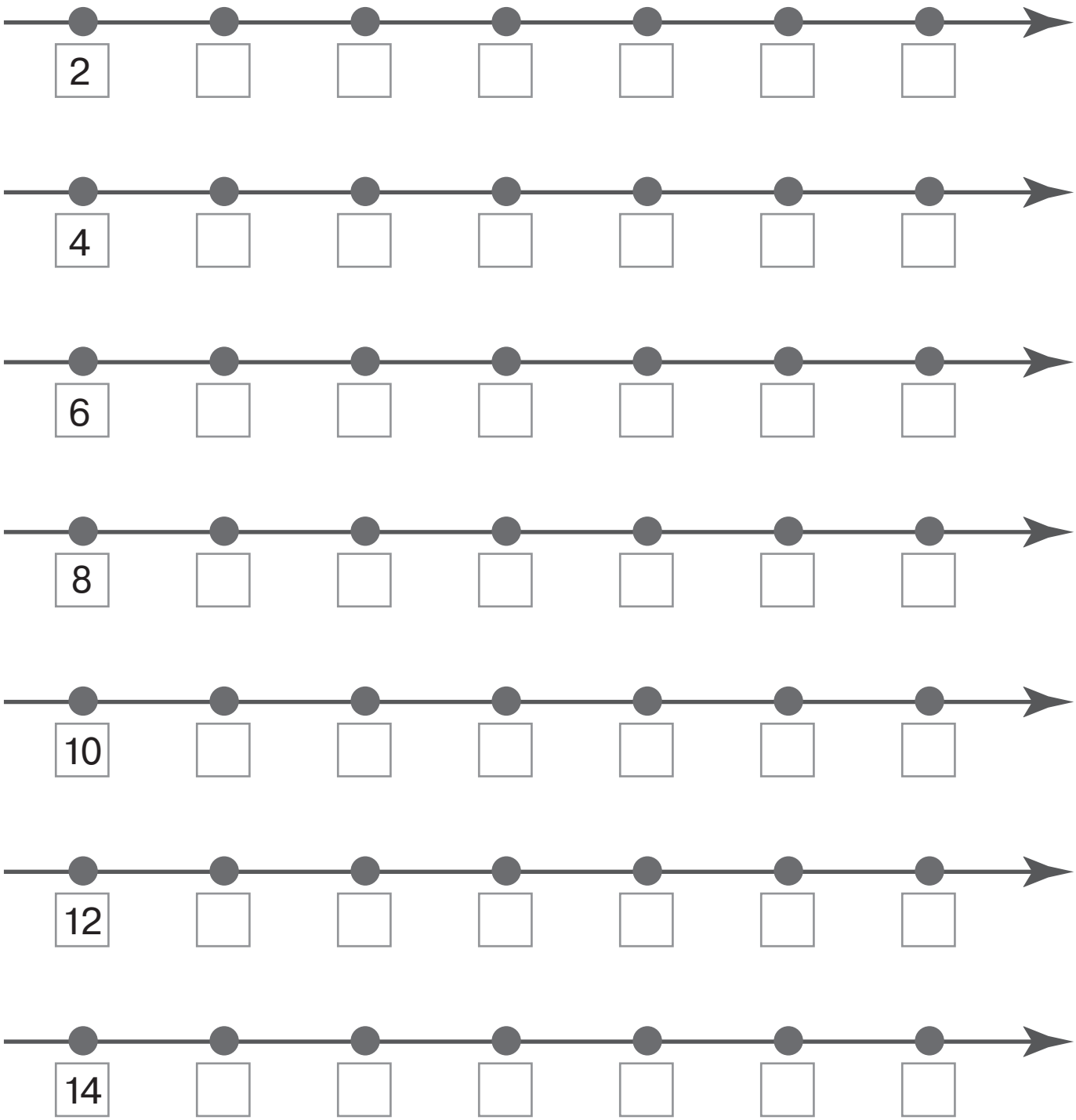

Write each step on the number line

Count by 2s from the given number

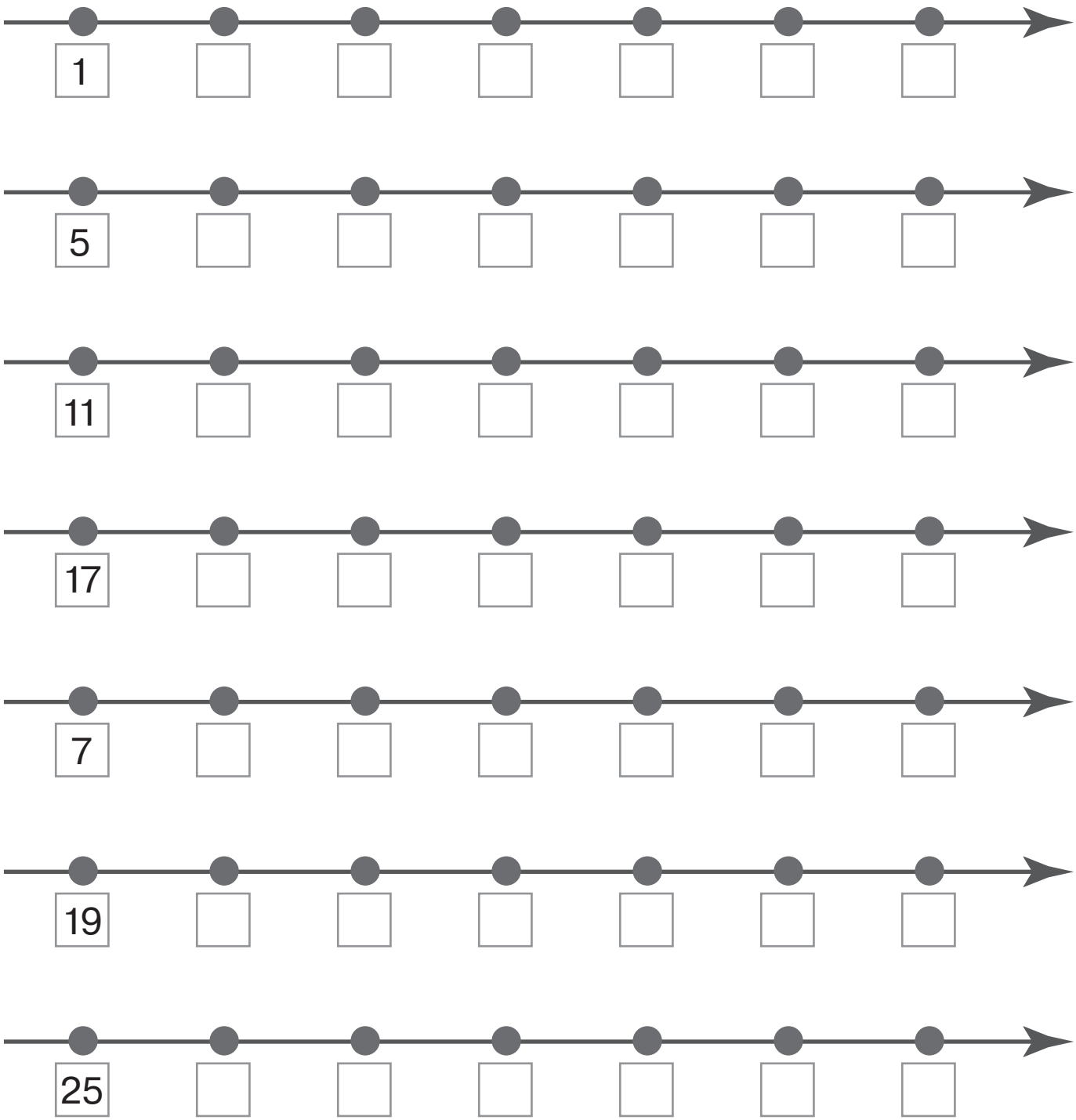

Write each step on the number line